Chapter 6
Work Energy and Power

NCERT Exercise

Question 1:

The sign of work done by a force on a body is important to understand. State carefully if the following quantities are positive or negative:
(a) work done by a man in lifting a bucket out of a well by means of a rope tied to the bucket.
(b) work done by gravitational force in the above case,
(c) work done by friction on a body sliding down an inclined plane,
(d) work done by an applied force on a body moving on a rough horizontal plane with uniform velocity,
(e) work done by the resistive force of air on a vibrating pendulum in bringing it to rest.

Solution 1:

(a) Positive
In the given case, force and displacement are in the same direction. Hence, the sign of work done is positive. In this case, the work is done on the bucket.
(b) Negative
In the given case, the direction of force (vertically downward) and displacement (vertically upward) are opposite to each other. Hence, the sign of work done is negative.
(c) Negative
Since the direction of frictional force is opposite to the direction of motion, the work done by frictional force is negative in this case.
(d) Positive
Here the body is moving on a rough horizontal plane. Frictional force opposes the motion of the body. Therefore, in order to maintain a uniform velocity, a uniform force must be applied to the body. Since the applied force acts in the direction of motion of the body, the work done is positive.
(e) Negative
The resistive force of air acts in the direction opposite to the direction of motion of the pendulum. Hence, the work done is negative in this case.

Kopykitab
Same textbooks, Khuk away

Question 2:

A body of mass 2 kg initially at rest moves under the action of an applied horizontal force of 7 N on a table with coefficient of kinetic friction = 0.1.
Compute the
(a) work done by the applied force in 10 s,
(b) work done by friction in 10 s,
(c) work done by the net force on the body in 10 s,
(d) change in kinetic energy of the body in 10 s,
and interpret your results.

Solution 2:

Mass of the body, $m = 2$ kg

Applied force, $F = 7$ N
Coefficient of kinetic friction, $\mu = 0.1$
Initial velocity, $u = 0$
Time, $t = 10$ s
The acceleration produced in the body by the applied force is given by Newton's second law of motion as:
$a' = F/m = 7/2 = 3.5\ ms^{-2}$ Frictional force is given as:
$f = \mu mg$
$= 0.1 \times 2 \times 9.8 = -1.96$ N
The acceleration produced by the frictional force:
$a'' = -1.96/2 = -0.98\ ms^{-2}$
Total acceleration of the body: $a' + a''$
$= 3.5 + (-0.98) = 2.52\ ms^{-2}$
The distance travelled by the body is given by the equation of motion:
$s = ut + (1/2)at^2$
$= 0 + (1/2) \times 2.52 \times (10)^2 = 126\ m$
(a) Work done by the applied force, $W_a = F \times s = 7 \times 126 = 882\ J$
(b) Work done by the frictional force, $W_f = F \times s = -1.96 \times 126 = -247\ J$
(c) Net force = 7 + (–1.96) = 5.04 N
Work done by the net force, $W_{net} = 5.04 \times 126 = 635\ J$
(d) From the first equation of motion, final velocity can be calculated as:
$v = u + at$
$= 0 + 2.52 \times 10 = 25.2$ m/s

Change in kinetic energy $= (1/2)mv^2 - (1/2)mu^2$

$= (1/2)\times 2\left(v^2 - u^2\right) = (25.2)^2 - 0^2 = 635\ J$

Question 3:

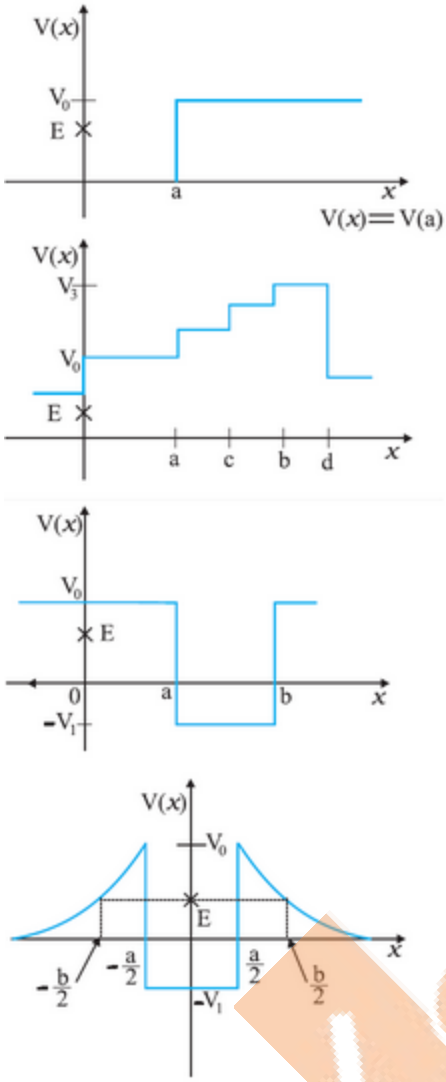

Fig. 6.11

Given in figure are examples of some potential energy functions in one dimension. The total energy of the particle is indicated by a cross on the ordinate axis. In each case, specify the regions, if any, in which the particle cannot be found for the given energy. Also, indicate the minimum total energy the particle must have in each case. Think of simple physical contexts for which these potential energy shapes are relevant.

Kopykitab
Same textbooks, klick away

Solution 3:

Total energy of a system is given by the relation:

E = P.E. + K. E.

∴ K.E. = E – P.E.

Kinetic energy of a body is a positive quantity. It cannot be negative. Therefore, the particle will not exist in a region where K.E. becomes negative.

(i) For $x>a$, $P.E.\ (V_0)\ >E$

∴ K.E. becomes negative. Hence, the object cannot exist in the region x > a.

Kopykitab
Same textbooks, klick away

(ii) For $x<a$ and $x>b$, $P.E.\ (V_0)\ >E.$

∴ K.E. becomes negative. Hence the object cannot be present in the region x < a and x > b.

(iii) $x>a$ and $x<b$; $-V_1$

In the given case, the condition regarding the positivity of K.E. is satisfied only in the region between $x > a$ and $x < b$.
The minimum potential energy in this case is $-V_1$. Therefore, K.E. $=E-(-V_1)\ =E+V_1$.
Therefore, for the positivity of the kinetic energy, the total energy of the particle must be greater than $-V_1$. So, the minimum total energy the particle must have is $-V_1$.

(iv) –b/2 < x < a/2; a/2 < x < b/2; -V_1

In the given case, the potential energy (V_0) of the particle becomes greater than the total energy (E) for $-b/2\ <\ x\ <b/2$ and $-a/2\ <\ x<a/2$. Therefore, the particle will not exist in these regions.
The minimum potential energy in this case is $-V_1$. Therefore, $K.E.\ =E-(-V_1)\ =E+V_1$.
Therefore, for the positivity of the kinetic energy, the total energy of the particle must be greater than $-V_1$. So, the minimum total energy the particle must have is $-V_1$.

Question 4:

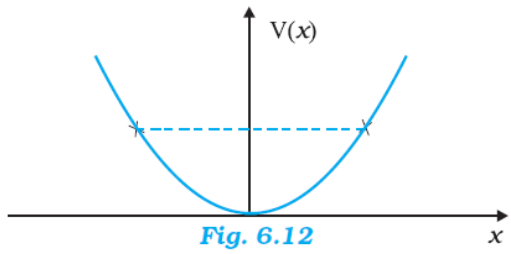

Fig. 6.12

The potential energy function for a particle executing linear simple harmonic motion is given by $V(x)=kx^2/2$, where k is the force constant of the oscillator. For $k\ =0.5\ N\ m^{-1}$, the graph of $V(x)$ versus x is shown in Fig. 6.12. Show that a particle of total energy 1 J moving under this potential must 'turn back' when it reaches $x=\ \pm\ 2\ m$.

Solution 4:

Total energy of the particle, $E = 1$ J

Force constant, $k = 0.5\ N\ m^{-1}$

Kinetic energy of the particle, $K = (1/2)mv^2$

According to the conservation law:

$E = V + K$

$1 = (1/2)kx^2 + (1/2)mv^2$

At the moment of 'turn back', velocity (and hence K) becomes zero.

$\therefore 1 = (1/2)kx^2$

$(1/2) \times 0.5x^2 = 1$

$x^2 = 4$

$x = \pm 2$

Hence, the particle turns back when it reaches $x = \pm 2\ m$.

Kopykitab
Same textbooks, klick away

Question 5:

Answer the following:

(a) The casing of a rocket in flight burns up due to friction. At whose expense is the heat energy required for burning obtained? The rocket or the atmosphere?

(b) Comets move around the sun in highly elliptical orbits. The gravitational force on the comet due to the sun is not normal to the comet's velocity in general. Yet the work done by the gravitational force over every complete orbit of the comet is zero. Why?

(c) An artificial satellite orbiting the earth in very thin atmosphere loses its energy gradually due to dissipation against atmospheric resistance, however small. Why then does its speed

increase progressively as it comes closer and closer to the earth?

(d)

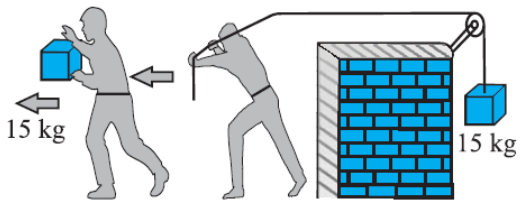

Fig. 6.13

In Fig. 6.13(i) the man walks 2 m carrying a mass of 15 kg on his hands. In Fig. 6.13(ii), he walks the same distance pulling the rope behind him. The rope goes over a pulley, and a mass of 15 kg hangs at its other end. In which case is the work done greater?

Solution 5:

(a) Rocket

The burning of the casing of a rocket in flight (due to friction) results in the reduction of the mass of the rocket.
According to the conservation of energy:
Total energy = Potential energy + Kinetic energy
$= mgh + (1/2)mv^2$
The reduction in the rocket's mass causes a drop in the total energy. Therefore, the heat energy required for the burning is obtained from the rocket.
(b) Gravitational force is a conservative force. Since the work done by a conservative force over a closed path is zero, the work done by the gravitational force over every complete orbit of a comet is zero.
(c) When an artificial satellite, orbiting around earth, moves closer to earth, its potential energy decreases because of the reduction in the height. Since the total energy of the system remains constant, the reduction in P.E. results in an increase in K.E. Hence, the velocity of the satellite increases. However, due to atmospheric friction, the total energy of the satellite decreases by a small amount.
(d) <u>Work done in fig 6.13 (i)</u>
Mass, m = 15 kg
Displacement, s = 2 m
Work done, $W = Fs\ Cos\theta$
Where, θ = Angle between force and displacement
$= mgs\cos\theta = 15 \times 2 \times 9.8 \cos 90^0$
= 0
<u>Work done in fig 6.13 (ii)</u>
Mass, $m = 15\ kg$
Displacement, $s = 2\ m$
Here, the direction of the force applied on the rope and the direction of the displacement of the

rope are same.
Therefore, the angle between them, $\theta = 0°$
Since cos $0° = 1$
Work done, $W = Fs\cos\theta = mgs$
$= 15 \times 9.8 \times 2 = 294\ J$
Hence, more work is done in the *Fig.* 6.13 (ii).

Question 6:

Underline the correct alternative:

(a) When a conservative force does positive work on a body, the potential energy of the body increases/decreases/remains unaltered.
(b) Work done by a body against friction always results in a loss of its kinetic/potential energy.
(c) The rate of change of total momentum of a many-particle system is proportional to the external force/sum of the internal forces on the system.
(d) In an inelastic collision of two bodies, the quantities which do not change after the collision are the total kinetic energy/total linear momentum/total energy of the system of two bodies.

Solution 6:

(a) Decreases
A conservative force does a positive work on a body when it displaces the body in the direction of force. As a result, the body advances toward the centre of force. It decreases the separation between the two, thereby decreasing the potential energy of the body.
(b) Kinetic energy
The work done against the direction of friction reduces the velocity of a body. Hence, there is a loss of kinetic energy of the body.
(c) External force
Internal forces, irrespective of their direction, cannot produce any change in the total momentum of a body. Hence, the total momentum of a many- particle system is proportional to the external forces acting on the system.
(d) Total linear momentum
The total linear momentum always remains conserved whether it is an elastic collision or an inelastic collision.

Kopykitab
Same textbooks, klick away

Question 7:

State if each of the following statements is true or false. Give reasons for your answer.
(a) In an elastic collision of two bodies, the momentum and energy of each body is conserved.
(b) Total energy of a system is always conserved, no matter what internal and external forces on the body are present.
(c) Work done in the motion of a body over a closed loop is zero for every force in nature.
(d) In an inelastic collision, the final kinetic energy is always less than the initial kinetic energy of the system.

Solution 7:

(a) False
In an elastic collision, the total energy and momentum of both the bodies, and not of each individual body, is conserved.
(b) False
The external forces on the body may change the total energy of the body.
(c) False
The work done in the motion of a body over a closed loop is zero for a conservation force only.
(d) True
In an inelastic collision, the final kinetic energy is always less than the initial kinetic energy of the system. This is because in such collisions, there is always a loss of energy in the form of heat, sound, etc.

Kopykitab
Same textbooks, Kwik away

Question 8:

Answer carefully, with reasons:
(a) In an elastic collision of two billiard balls, is the total kinetic energy conserved during the short time of collision of the balls (i.e. when they are in contact)?
(b) Is the total linear momentum conserved during the short time of an elastic collision of two balls?
(c) What are the answers to (a) and (b) for an inelastic collision?
(d) If the potential energy of two billiard balls depends only on the separation distance between their centres, is the collision elastic or inelastic? (Note, we are talking here of potential energy corresponding to the force during collision, not gravitational potential energy).

Solution 8:

(a) No

K.E. is not conserved during the given elastic collision, K.E. before and after collision is the same. In fact during collision, K.E. of the balls gets converted into potential energy.
(b) Yes
In an elastic collision, the total linear momentum of the system always remains conserved.
(c) No; Yes
In an inelastic collision, there is always a loss of kinetic energy, i.e., the total kinetic energy of the billiard balls before collision will always be greater than that after collision.
The total linear momentum of the system of billiards balls will remain conserved even in the case of an inelastic collision.
(d) Elastic
In the given case, the forces involved are conservation. This is because they depend on the separation between the centres of the billiard balls. Hence, the collision is elastic.

Question 9:

A body is initially at rest. It undergoes one-dimensional motion with constant acceleration. The power delivered to it at time t is proportional to
$(i)t^{1/2}$ $(ii)t$ $(iii)t^{3/2}$ $(iv)t^2$

Solution 9:

From,
$v=u+at$
$v=0+at=at$
$As\ power, P=F\times v$
$\therefore P=(ma)\times at=ma^2t$
As m and a are constants, therefore, $P\propto t$
Hence, right choice is $(ii)t$

Question 10:

A body is moving unidirectionally under the influence of a source of constant power. Its displacement in time t is proportional to
$(i)t^{1/2}$ $(ii)t$ $(iii)t^{3/2}$ $(iv)t^2$

Kopykitab
Same textbooks, klick away

Solution 10:

$$As\ power, P = force \times velocity$$
$$P = \left[MLT^{-2}\right]\left[LT^{-1}\right] = \left[ML^2T^{-3}\right] = constant$$
$$As, P = \left[ML^2T^{-3}\right]$$

$$\therefore L^2T^{-3} = constant$$
$$or, L^2/T^3 = constant$$
$$\therefore L^2 \propto T^3$$
$$or, L \propto T^{3/2}$$

Hence, right choice is $(iii)\, t^{3/2}$

Question 11:

A body constrained to move along the z-axis of a coordinate system is subject to a constant force F given by

$$F = -\hat{i} + 2\hat{j} + 3\text{kN}$$

Where i, j, k are unit vectors along the x-, y- and z-axis of the system respectively. What is the work done by this force in moving the body a distance of 4 m along the z-axis?

Solution 11:

Force exerted on the body, $F = -\hat{i} + 2\hat{j} + 3\text{kN}$

Displacement, S = 4KM

Work done, W = F.s

$$= \left(-\hat{i} + 2j + 3k\right).\left(4k\right)$$
$$= 0 + 0 + 3 \times 4$$
$$= 12J$$

Hence, 12 J of work is done by the force on the body.

Kopykitab
Same textbooks, klick away

Question 12:

An electron and a proton are detected in a cosmic ray experiment, the first with kinetic energy $10\ keV$, and the second with $100\ keV$. Which is faster, the electron or the proton? Obtain the ratio of their speeds. (electron mass $= 9.11 \times 10^{-31}\ kg$, proton mass $= 1.67 \times 10^{-27}\ kg$, $1\ eV = 1.60 \times 10^{-19}\ J$).

Solution 12:

Mass of the electron, $m_e = 9.11 \times 10^{-31}\ kg$

Mass of the proton, $m_p = 1.67 \times 10^{-27}\ kg$

Kinetic energy of the electron, $E_{Ke} = 10\ keV = 10^4\ eV$

$= 10^4 \times 1.60 \times 10^{-19}$

$= 1.60 \times 10^{-15}\ J$

Kinetic energy of the proton, $E_{Kp} = 100\ keV = 10^5\ eV = 1.60 \times 10^{-14}\ J$

For the velocity of an electron v_e, its kinetic energy is given by the relation:

$E_{Ke} = (1/2)\ mv_e^2$

$\therefore v_e = (2E_{Ke}\ /\ m)^{1/2}$

$= \left(2\times1.60\times10^{-15}\ /\ 9.11\times10^{-31}\right)^{1/2} = 5.93\times10^7\ m/s$

For the velocity of a proton v_p, its kinetic energy is given by the relation:

$E_{Kp} = (1/2)mv_p^2$

$v_p = \left(2\times1.6\times10^{-14}\ /\ 1.67\times10^{-27}\right)^{1/2} = 4.38\times10^6\ m/s$

Hence, the electron is moving faster than the proton.
The ratio of their speeds

$v_e\ /v_p = 5.93\times10^7\ /\ 4.38\times10^6 = 13.54\ :\ 1$

Electron is faster; Ratio of speeds is 13.54 : 1

Question 13:

A rain drop of radius 2 mm falls from a height of 500 m above the ground. It falls with decreasing acceleration (due to viscous resistance of the air) until at half its original height, it attains its maximum (terminal) speed, and moves with uniform speed thereafter. What is the work done by the gravitational force on the drop in the first and second half of its journey? What is the work done by the resistive force in the entire journey if its speed on reaching the ground is $10\ m\ s^{-1}$?

Solution 13:

Radius of the rain drop, $r = 2\ mm = 2 \times 10^{-3}\ m$

Volume of the rain drop, $V = (4/3)\pi r^3$

$= (4/3)\times 3.14\times(2\times10^{-3})^3\ m^{-3}$

Density of water, $\rho = 10^3\ kg\ m^{-3}$

Mass of the rain drop, $m = \rho V$

$= (4/3)\times 3.14\times(2\times10^{-3})^3\times10^3\ kg$

Gravitational force, $F = mg$

$= (4/3)\times 3.14\times(2\times10^{-3})^3\times10^3\times9.8\ N$

The work done by the gravitational force on the drop in the first half of its journey:

$W_I = Fs$

$=(4/3)\times 3.14\times(2\times10^{-3})^3\times10^3\times9.8\times250 = 0.082\ J$

This amount of work is equal to the work done by the gravitational force on the drop in the second half of its journey, i.e., $W_{II}, = 0.082\ J$

As per the law of conservation of energy, if no resistive force is present, then the total energy of the rain drop will remain the same.

∴Total energy at the top:

$E_T = mgh + 0$

$= (4/3)\times 3.14\times(2\times10^{-3})^3\times10^3\times9.8\times500\times10^{-5}$

$= 0.164\ J$

Due to the presence of a resistive force, the drop hits the ground with a velocity of 10 m/s.

∴Total energy at the ground:

$E_G = (1/2)\ mv^2 + 0$

$= (1/2)\times(4/3)\times 3.14\times(2\times10^{-3})^3\times10^3\times9.8\times(10)^2$

$= 1.675\times10^{-3}\ J$

$\therefore$Resistive force $= E_G - E_T = -0.162\ J$

Question 14:

A molecule in a gas container hits a horizontal wall with speed $200\ m\ s^{-1}$ and angle $30°$ with the normal, and rebounds with the same speed. Is momentum conserved in the collision? Is the collision elastic or inelastic?

Solution 14:

The momentum of the gas molecule remains conserved whether the collision is elastic or inelastic.
The gas molecule moves with a velocity of 200 m/s and strikes the stationary wall of the container, rebounding with the same speed.
It shows that the rebound velocity of the wall remains zero. Hence, the total kinetic energy of the molecule remains conserved during the collision. The given collision is an example of an elastic collision.

Question 15:

A pump on the ground floor of a building can pump up water to fill a tank of volume $30\ m^3$ in 15 min. If the tank is 40 m above the ground, and the efficiency of the pump is 30%, how much electric power is consumed by the pump?

Solution 15:

Volume of the tank, $V = 30\ m^3$

Time of operation, $t = 15\ min = 15 \times 60 = 900\ s$
Height of the tank, $h = 40\ m$
Efficiency of the pump, $\eta = 30\ \%$

Density of water, $\rho = 10^3\, kg/m^3$

Mass of water, $m = \rho V = 30 \times 10^3\, kg$

Output power can be obtained as:

$P_0 =$ Work done / Time $= mgh/t$

$= 30\times10^3\times9.8\times40 \;/\; 900 \;= 13.067\times10^3\, W$

For input power P_i,, efficiency η, is given by the relation:

$\eta = P_0/P_i = 30\%$

$P_i = 13.067\times100\times10^3 \;/\; 30$

$= 0.436\times10^5\, W \;= 43.6\, kW$

Question 16:

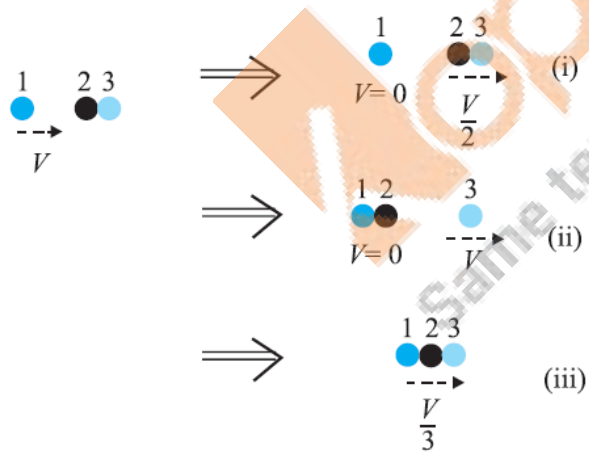

Fig. 6.14

Two identical ball bearings in contact with each other and resting on a frictionless table are hit head-on by another ball bearing of the same mass moving initially with a speed V. If the collision is elastic, which of the following figure is a possible result after collision?

Solution 16:

It can be observed that the total momentum before and after collision in each case is constant. For an elastic collision, the total kinetic energy of a system remains conserved before and after collision.

For mass of each ball bearing m, we can write:

Total kinetic energy of the system before collision:

$= (1/2)mV^2 + (1/2)(2m)\times 0^2$

$= (1/2)mV^2$

Case (i)

Total kinetic energy of the system after collision:

$= (1/2)m\times 0 + (1/2)\ (2m)\ (V/2)^2$

$= (1/4)mV^2$

Hence, the kinetic energy of the system is not conserved in case (i).

Case (ii)

Total kinetic energy of the system after collision:

$= (1/2)(2m)\times 0 + (1/2)mV^2$

$= (1/2)mV^2$

Hence, the kinetic energy of the system is conserved in case (ii).

Case (iii)

Total kinetic energy of the system after collision:

$= (1/2)(3m)(V/3)^2$

$= (1/6)mV^2$

Hence, the kinetic energy of the system is not conserved in case (iii).

Hence, Case II is the only possibility.

Zoopykitab
Same textbooks, klick away

Question 17:

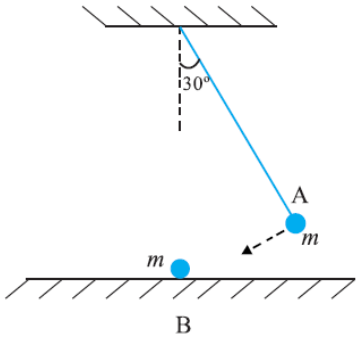

Fig. 6.15

The bob A of a pendulum released from $30°$ to the vertical hits another bob B of the same mass at rest on a table as shown in figure. How high does the bob A rise after the collision? Neglect the size of the bobs and assume the collision to be elastic.

Solution 17:

The bob A will not rise because when two bodies of same mass undergo an elastic collision, their velocities are interchanged. After collision, ball A will come to rest and the ball B would move with the velocity of A, *Fig.* 6.15. Thus the bob A will not rise after the collision.

Question 18:

The bob of a pendulum is released from a horizontal position. If the length of the pendulum is 1.5 m, what is the speed with which the bob arrives at the lowermost point, given that it dissipated 5% of its initial energy against air resistance?

Solution 18:

Length of the pendulum, $l = 1.5\ m$
Mass of the bob = m
Energy dissipated = 5%
According to the law of conservation of energy, the total energy of the system remains constant.
<u>At the horizontal position:</u>
Potential energy of the bob, $E_P = mgl$
Kinetic energy of the bob, $E_K = 0$
Total energy $= mgl \ldots$ (**i**)
<u>At the lowermost point (mean position):</u>
Potential energy of the bob, $E_P = 0$
Kinetic energy of the bob, $E_K = (1/2)mv^2$
Total energy $E_x = (1/2)mv^2$ ....(**ii**)
As the bob moves from the horizontal position to the lowermost point, 5% of its energy gets dissipated.
The total energy at the lowermost point is equal to 95% of the total energy at the horizontal point, i.e.,
$(1/2)mv^2 = (95/100)mgl$
$\therefore v = (2 \times 95 \times 1.5 \times 9.8\ /\ 100)^{1/2}$
$= 5.28\ m/s$

Koppykitab
Same textbooks, klick away

Question 19:

A trolley of mass 300 kg carrying a sandbag of 25 kg is moving uniformly with a speed of 27 km/h on a frictionless track. After a while, sand starts leaking out of a hole on the floor of the trolley at the rate of. 0. 0.05 kg/s. What is the speed of the trolley after the entire sand bag is empty?

Solution 19:

As the trolley carrying the sand bag is moving uniformly, therefore, external force on the system = 0.
When the sand leaks out, it does not lead to the application of any external force on the trolley. Hence, the speed of the trolley shall not change.

Question 20:

A body of mass 0.5 kg travels in a straight line with velocity $v = ax^{3/2}$ where $a = 5\ m^{1/2}\ s^{-1}$. What is the work done by the net force during its displacement from $x = 0$ to $x = 2\ m$?

Solution 20:

Mass of the body, $m = 0.5\ kg$

Velocity of the body is governed by the equation, $v = ax^{3/2}$ *and* $a = 5\ m^{1/2}\ s^{-1}$
Initial velocity, u at (x=0) = 0
Final velocity v at (x = 2m) = $10\sqrt{2}m/s$
Work done, W = Change in kinetic energy

$= (1/2)m(v^2 - u^2)$

$= (1/2)\times 0.5\ [\ (10\sqrt{2})^2 - 0^2]$

$= (1/2)\times 0.5\times 10\times 10\times 2$

$= 50\ J$

Kopykitab
Same textbooks, klick away

Question 21:

The blades of a windmill sweep out a circle of area A. (a) If the wind flows at a velocity v perpendicular to the circle, what is the mass of the air passing through it in time t ?(b) What is the kinetic energy of the air? (c) Assume that the windmill converts 25% of the wind's energy into electrical energy, and that $A = 30\ m^2, v = 36$ km/h and the density of air is $1.2\ kg\ m^{-3}$. What is the electrical power produced?

Solution 21:

Area of the circle swept by the windmill $= A$

Velocity of the wind $= v$

Density of air $= \rho$

(a) Volume of the wind flowing through the windmill per sec $= Av$

Mass of the wind flowing through the windmill per sec $= \rho Av$

Mass m, of the wind flowing through the windmill in time $t = \rho Avt$

(b) Kinetic energy of air $= (1/2)mv^2$

$= (1/2)(\rho Avt)v^2 = (1/2)\rho Av^3 t$

(c) Area of the circle swept by the windmill $= A = 30\ m^2$

Velocity of the wind $= v = 36\ km/h$

Density of air, $\rho = 1.2\ kg\ m^{-3}$

Electric energy produced = 25% of the wind energy

$= (25/100) \times Kinetic\ energy\ of\ air$

$= (1/8)\rho Av^3 t$

Electrical power = Electrical energy / Time

$= (1/8)\rho Av^3 t\ /\ t$

$= (1/8)\rho Av^3$

$= (1/8) \times 1.2 \times 30 \times (10)^3$

$= 4.5\ kW$

Kopykitab
Same textbooks, klick away

Question 22:

A person trying to lose weight (dieter) lifts a 10 kg mass, one thousand times, to a height of 0.5 m each time. Assume that the potential energy lost each time she lowers the mass is dissipated. (a) How much work does she do against the gravitational force? (b) Fat supplies $3.8 \times 10^7 J$ of energy per kilogram which is converted to mechanical energy with a 20% efficiency rate. How much fat will the dieter use up?

Solution 22:

(a) Mass of the weight, $m = 10\ kg$

Height to which the person lifts the weight, $h = 0.5\ m$
Number of times the weight is lifted, $n = 1000$
∴Work done against gravitational force:
$= n(mgh)$
$= 1000 \times 10 \times 9.8 \times 0.5 = 49\ kJ$
(b) Energy equivalent of 1 kg of fat $= 3.8 \times 10^7\ J$
Efficiency rate $= 20\%$
Mechanical energy supplied by the person's body:
$= (20/100) \times 3.8 \times 10^7\ J$
$= (1/5) \times 3.8 \times 10^7\ J$
Equivalent mass of fat lost by the dieter:
$= [1/(1/5) \times 3.8 \times 10^7\ ] \times 49 \times 10^3$
$= (245\ /\ 3.8) \times 10^{-4} = 6.45 \times 10^{-3}\ kg$

Kopykitab
Same textbooks, klick away

Question 23:

A family uses 8 kW of power. (a) Direct solar energy is incident on the horizontal surface at an average rate of 200 W per square meter. If 20% of this energy can be converted to useful electrical energy, how large an area is needed to supply 8 kW? (b) Compare this area to that of the roof of a typical house.

Solution 23:

(a) Power used by the family, $P = 8\ kW = 8 \times 10^3\ W$

Solar energy received per square metre = 200 W
Efficiency of conversion from solar to electricity energy $= 20\ \%$
Area required to generate the desired electricity = A
As per the information given in the question, we have:

$$8\times10^3 = 20\%\times(A\times200)$$
$$= (20\ /100)\times A\times200$$
$$\therefore A = 8\times10^3\ /\ 40\ = 200\ m^2$$

(b) The area of a solar plate required to generate 8 kW of electricity is almost equivalent to the area of the roof of a building having dimensions $14\ m\ \times\ 14\ m.$ ($\approx\sqrt{200}$).

Additional Exercise

Question 24:

A bullet of mass 0.012 kg and horizontal speed $70\ m\ s^{-1}$ strikes a block of wood of mass 0.4 kg and instantly comes to rest with respect to the block. The block is suspended from the ceiling by means of thin wires. Calculate the height to which the block rises. Also, estimate the amount of heat produced in the block.

Solution 24:

Mass of the bullet, m = 0.012 kg

Initial speed of the bullet, $u_b = 70\ m/s$
Mass of the wooden block, M = 0.4 kg
Initial speed of the wooden block, $u_B = 0$
Final speed of the system of the bullet and the block = V
Applying the law of conservation of momentum:

$$mu_b + Mu_B = (m+M)v$$
$$0.012\times70\ +\ 0.4\times0\ =\ (0.012\ +\ 0.4)\ v$$
$$\therefore v = 0.84\ /\ 0.412\ =\ 2.04\ m/s$$

For the system of the bullet and the wooden block:
Mass of the system, $m'\ =\ 0.412\ kg$
Velocity of the system $=\ 2.04\ m/s$
Height up to which the system rises = h
Applying the law of conservation of energy to this system:
Potential energy at the highest point = Kinetic energy at the lowest point

$m'gh = (1/2)m'v^2$

$\therefore h = (1/2)(v^2/g)$

$= (1/2)\times(2.04)^2/9.8$

$= 0.2123$ m

The wooden block will rise to a height of 0.2123 m.

Heat produced = Kinetic energy of the bullet – Kinetic energy of the system

$= (1/2)mu^2 - (1/2)m'v^2 = (1/2)\times 0.012\times(70)^2 - (1/2)\times 0.412\times(2.04)^2$

$= 29.4 - 0.857 = 28.54\ J$

Question 25:

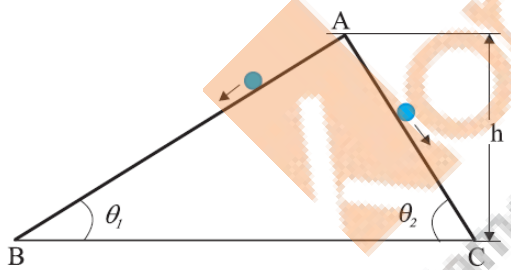

Fig. 6.16

Two inclined frictionless tracks, one gradual and the other steep meet at A from where two stones are allowed to slide down from rest, one on each track (figure). Will the stones reach the bottom at the same time? Will they reach there with the same speed? Explain.

Given $\theta_1 = 30°, \theta_2 = 60°$, and $h = 10\ m$, what are the speeds and times taken by the two stones?

Solution 25:

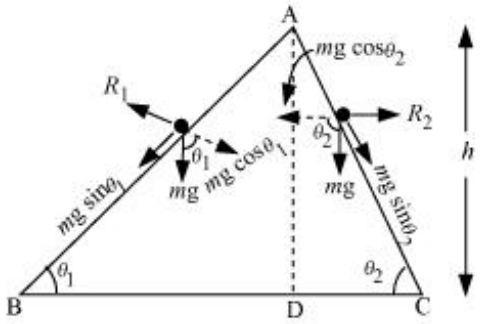

The given situation can be shown as in the following figure:

AB and AC are two smooth planes inclined to the horizontal at $\angle\theta_1$ and $\angle\theta_2$ respectively. As height of both the planes is the same, therefore, north the stones will reach the bottom with same speed.

As P.E. at O = K.E. at A = K.E. at B

$\therefore mgh = 1/2mv_1^2 = 1/2mv_2^2$

$\therefore v_1 = v_2$

As it is clear from *fig.* above, acceleration of the two blocks are $a_1 = g\sin\theta_1$ and $a_2 = g\sin\theta_2$

$As\ \theta_2 > \theta_1$

$\therefore a_2 > a_1$

From $v = u + at = 0 + at$

or, $t = v/a$

As $t \propto 1/a$, and $a_2 > a_1$

$\therefore t_2 < t_1$

i.e., Second stone will take lesser time and reach the bottom earlier than the first stone.

Kopykitab
Same textbooks, klick away!

Question 26:

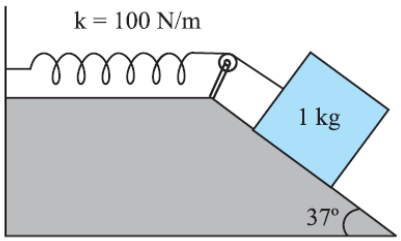

Fig. 6.17

A 1 kg block situated on a rough incline is connected to a spring of spring constant 100 N m^{-1} as shown in figure. The block is released from rest with the spring in the upstretched position. The block moves 10 cm down the incline before coming to rest. Find the coefficient of friction between the block and the incline. Assume that the spring has a negligible mass and the pulley is frictionless.

Solution 26:

Mass of the block, $m = 1$ kg
Spring constant, $k = 100\ N\ m^{-1}$
Displacement in the block, $x = 10\ cm = 0.1\ m$

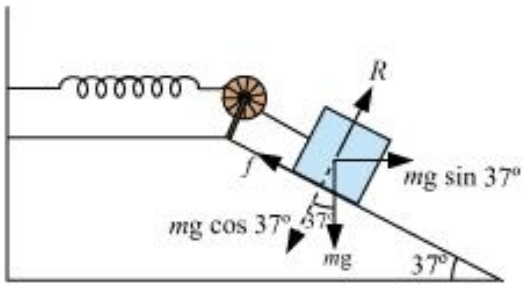

The given situation can be shown as in the following figure.

At equilibrium:

Normal reaction, $R = mg\ cos 37°$

Frictional force, $f = \mu R = mg\ Sin 37^0$
Where, μ is the coefficient of friction
Net force acting on the block $= mg\ sin 37° - f$
$= mg sin 37° - \mu mg cos 37°$
$= mg\left(sin 37° - \mu cos 37°\right)$
At equilibrium, the work done by the block is equal to the potential energy of the spring, i.e.,
$mg\left(sin 37° - \mu cos 37°\right)x = \left(1/2\right)kx^2$
$1 \times 9.8\ \left(Sin 37^0 - \mu cos 37°\right) = \left(1/2\right) \times 100 \times \left(0.1\right)$
$0.602 - \mu \times 0.799 = 0.510$
$\therefore \mu = 0.092\ /\ 0.799 = 0.115$

Kopykitab
Same textbooks, klick away

Question 27:

A bolt of mass 0.3 kg falls from the ceiling of an elevator moving down with an uniform speed of $7\ m\ s^{-1}$. It hits the floor of the elevator (length of the elevator = 3 m) and does not rebound. What is the heat produced by the impact? Would your answer be different if the elevator were stationary?

Solution 27:

Mass of the bolt, m = 0.3 kg
Speed of the elevator = 7 m/s
Height, $h = 3\ m$
Since the relative velocity of the bolt with respect to the lift is zero, at the time of impact, potential energy gets converted into heat energy.
Heat produced = Loss of potential energy
$= mgh = 0.3 \times 9.8 \times 3$
$= 8.82\ J$
The heat produced will remain the same even if the lift is stationary. This is because of the fact that the relative velocity of the bolt with respect to the lift will remain zero.

Question 28:

A trolley of mass 200 kg moves with a uniform speed of 36 km/h on a frictionless track. A child of mass 20 kg runs on the trolley from one end to the other (10 m away) with a speed of $4\ m\ s^{-1}$ relative to the trolley in a direction opposite to the its motion, and jumps out of the trolley. What is the final speed of the trolley? How much has the trolley moved from the time the child begins to run?

Solution 28:

Mass of the trolley, $M = 200\ kg$
Speed of the trolley, $v = 36\ km/h = 10\ m/s$
Mass of the boy, m = 20 kg
Initial momentum of the system of the boy and the trolley
$= (M+m)v$
$= (200 + 20) \times 10$
$= 2200\ kg\ m/s$

Let v' be the final velocity of the trolley with respect to the ground.

Final velocity of the boy with respect to the ground $= v' - 4$

Final momentum $= Mv' + m(v' - 4)$

$= 200v' + 20v' - 80$

$= 220v' - 80$

As per the law of conservation of momentum:

Initial momentum = Final momentum

$2200 = 220v' - 80$

$\therefore v' = 2280 / 220 = 10.36\, m/s$

Length of the trolley, $l = 10$ m

Speed of the boy, $v'' = 4\, m/s$

Time taken by the boy to run, $t = 10/4 = 2.5\, s$

$\therefore$ Distance moved by the trolley $= v'' \times t = 10.36 \times 2.5 = 25.9\, m$

Question 29:

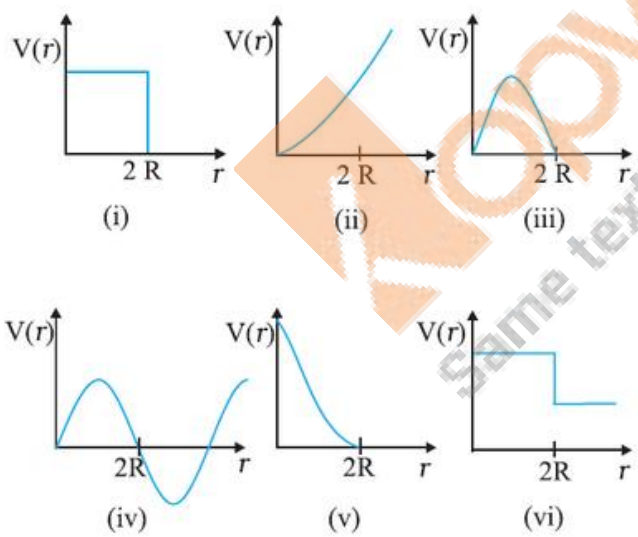

Fig. 6.18

Which of the following potential energy curves in figure cannot possibly describe the elastic collision of two billiard balls? Here r is the distance between centres of the balls.

Solution 29:

The potential energy of a system of two masses is inversely proportional to the separation between them. In the given case, the potential energy of the system of the two balls will decrease as they come closer to each other. It will become *zero* $(i.e.,\ V(r) = 0)$ when the

two balls touch each other, i.e., at $r = 2R$, where R is the radius of each billiard ball. The potential energy curves given in figures (i), (ii), (iii), (iv), and (vi) do not satisfy these two conditions. Hence, they do not describe the elastic collisions between them.

Question 30:

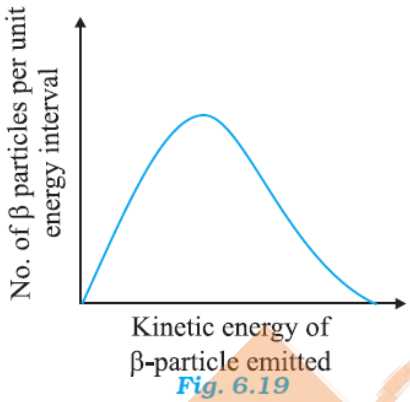

Fig. 6.19

Consider the decay of a free neutron at rest: $n \rightarrow p + e^-$

Show that the two-body decay of this type must necessarily give an electron of fixed energy and, therefore, cannot account for the observed continuous energy distribution in the $\beta - decay$ of a neutron or a nucleus (figure).

[Note: The simple result of this exercise was one among the several arguments advanced by W. Pauli to predict the existence of a third particle in the decay products of $\beta - decay$. This particle is known as neutrino. We now know that it is a particle of intrinsic spin ½ $(like\, e^-, p\, or\, n)$, but is neutral, and either massless or having an extremely small mass (compared to the mass of electron) and which interacts very weakly with matter. The correct decay process of neutron is: $n \rightarrow p + e^- + \nu$]

Solution 30:

The decay process of free neutron at rest is given as:

$n \rightarrow p + e^-$

From Einstein's mass-energy relation, we have the energy of electron as Δmc^2

Where,

Δm = Mass defect = Mass of neutron – (Mass of proton + Mass of electron)
c = Speed of light
Δm and c are constants. Hence, the given two-body decay is unable to explain the continuous energy distribution in the $\beta - decay$ of a neutron or a nucleus. The presence of neutrino ν on the LHS of the decay correctly explains the continuous energy distribution.

Kopykitab
Same textbooks, klick away